Name_____ Date_____

Adding to 5

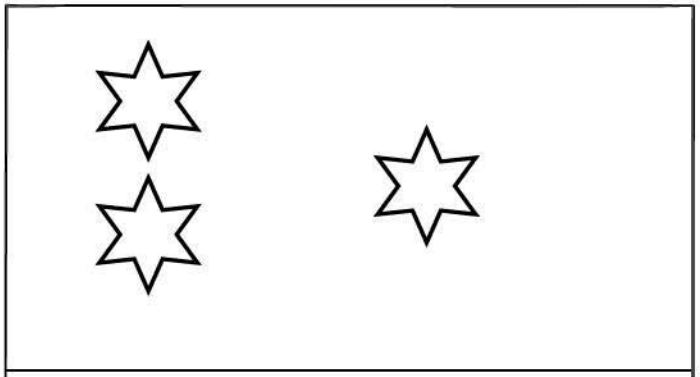

2 + 1 =

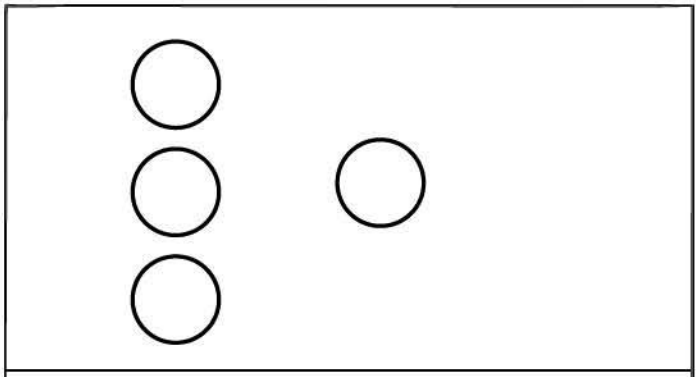

3 + 1 =

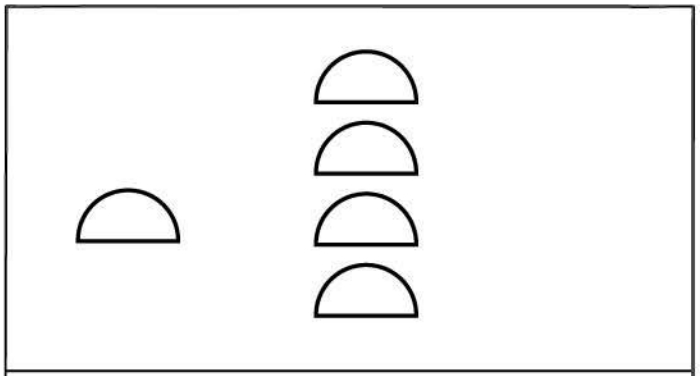

1 + 4 =

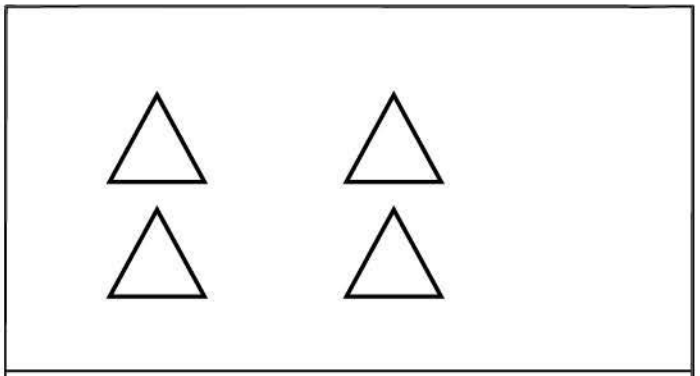

2 + 2 =

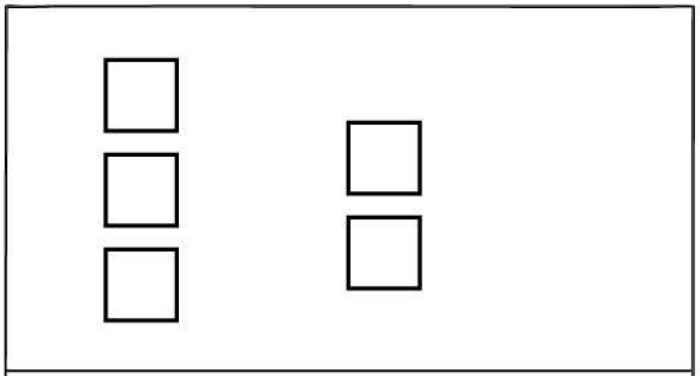

3 + 2 =

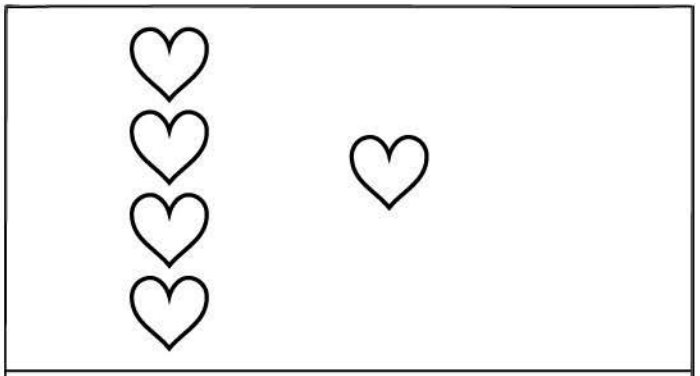

4 + 1 =